Sample Paper – INTELLIGENCE / REASONING

1. Roshan is moving towards south. He takes left turn and again takes left turn. In which direction he is moving now:-

   (a) East (b) West

   (c) North (d) South

2. Find the letter which is different from the rest: -

   (a) a (b) e

   (c) o (d) y

3. A man while working on alternate days earns Rs. 100 a day and spends Rs. 50 next day. In how many days will he achieve the target of earning Rs. 500/- :

   (a) 16 (b) 17

   (c) 18 (d) 20

4. In the number series 2, 6, 12, 20, 30, ____ what will come at '____' place:-

   (a) 36 (b) 38

   (c) 40 (d) 42

5. a, b, d, g, k, ___, what will come it '____' place:-

   (a) m (b) n

   (c) o (d) p

6. How many 25 paise coins will require to put in a bag for collecting total 5 rupees:-

   (a) 20 (b) 30

   (c) 40 (d) 50

7. Which of the following is most appropriate odd one form the rest three:

   (a) Ostrich (b) Kiwi

   (c) Penguin (d) Eagle

8. Which of the following no. is different than the other three nos. :-

   (a) 17 (b) 39

   (c) 57 (d) 93

Sample Paper – INTELLIGENCE / REASONING

9. Find the odd no. among the following four numbers :-

(a) 1 (b) 8

(c) 27 (d) 72

10. While driving towards East direction, a man turns 45° left. In which direction is he driving now: -

(a) North (b) South East

(c) North East (d) North West

11. A is B's sister. C is the B's mother. D is C's mother. How is D related to A:-

(a) Grandmother (b) Maternal Grandmother

(c) Aunt (d) Maternal Aunt

12. In a language COMPUTER is written is RFUVQNPC how will MOTER written in that language:-

(a) FUPNC (b) UFCNP

(c) CPNFU (d) UFNPC

13. Kitten: Cat **: :** ____: Lion

(a) Cub (b) puppy

(c) Foal (d) heifer

14. Free Kick: Football **: :** Smash : ?

(a) Badminton (b) Cricket

(c) Hockey (d) Kabaddi

15. mend : sewing : : edit : _____

(a) darn (b) Repair

(c) manuscript (d) makeshift

16. Fill in the blank.

rein : horse : : control panel :_____

(a) Pilot (b) Bit

(c) Plane (d) Rider

17.

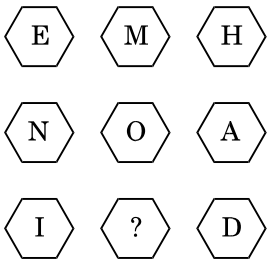

Which letter replaces the question mark ?

(a) N (b) O

(c) P (d) M

18. Choose the word that is a necessary part of the underlined word.

Guitar _____

(a) Band (b) Teacher

(c) Songs (d) Strings

19.

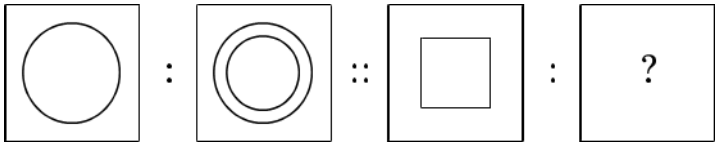

(1) 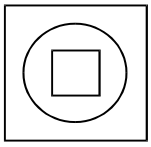 (2) 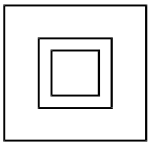 (3) 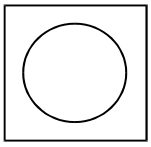 (4) 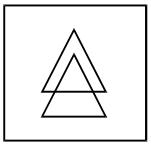

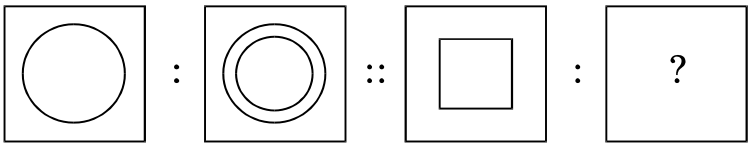

Complete the second pair by selecting the appropriate alternative.

(a). 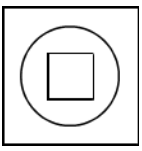 (b). 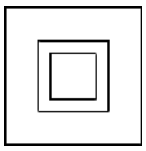 (C). 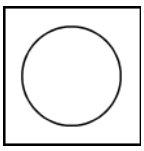 (d). 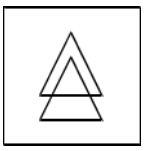

20.

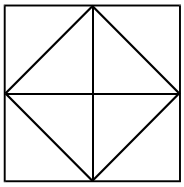

How many triangles are there in the figure given below?

(a) 4 (b) 12

(c) 16 (d) 10